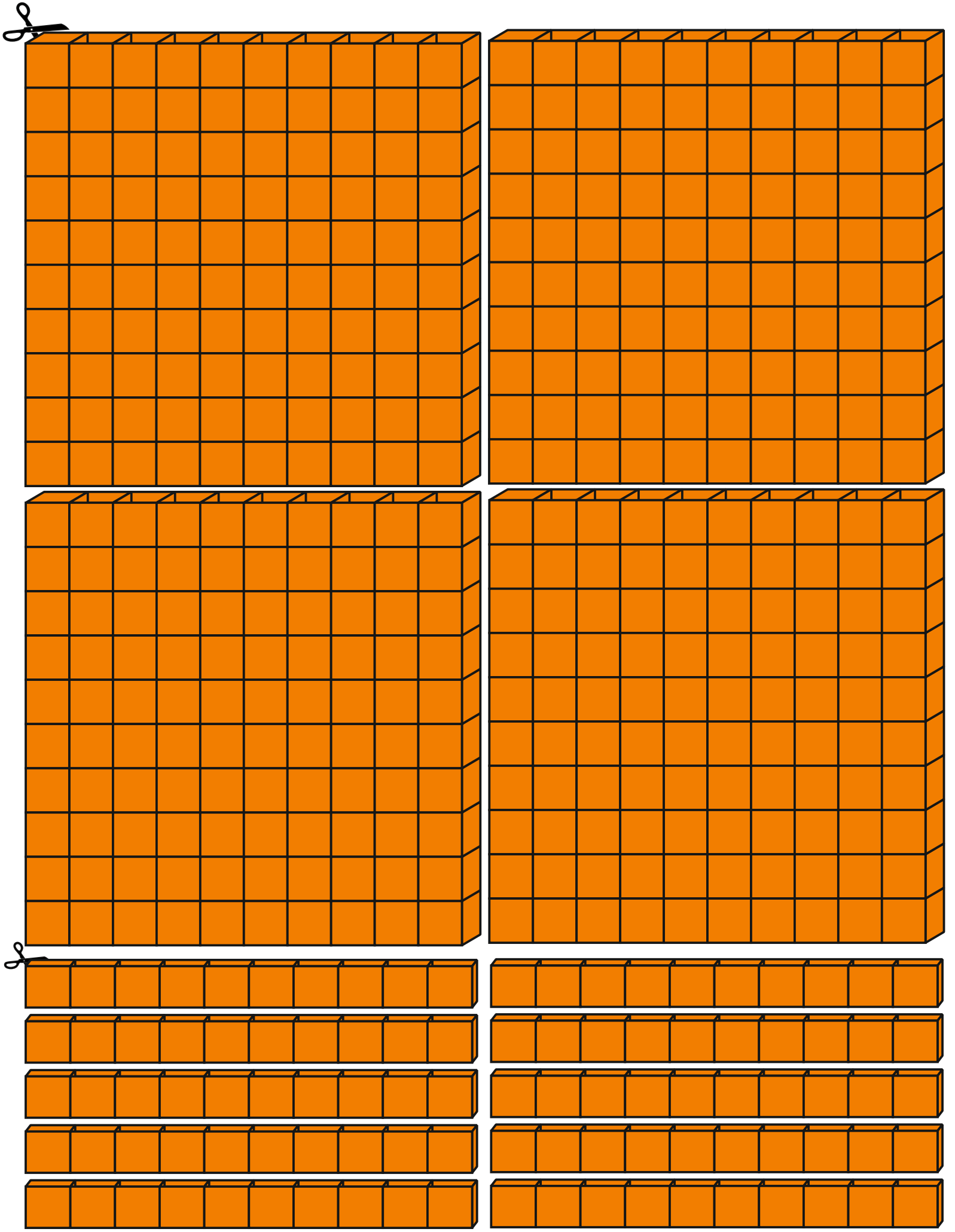

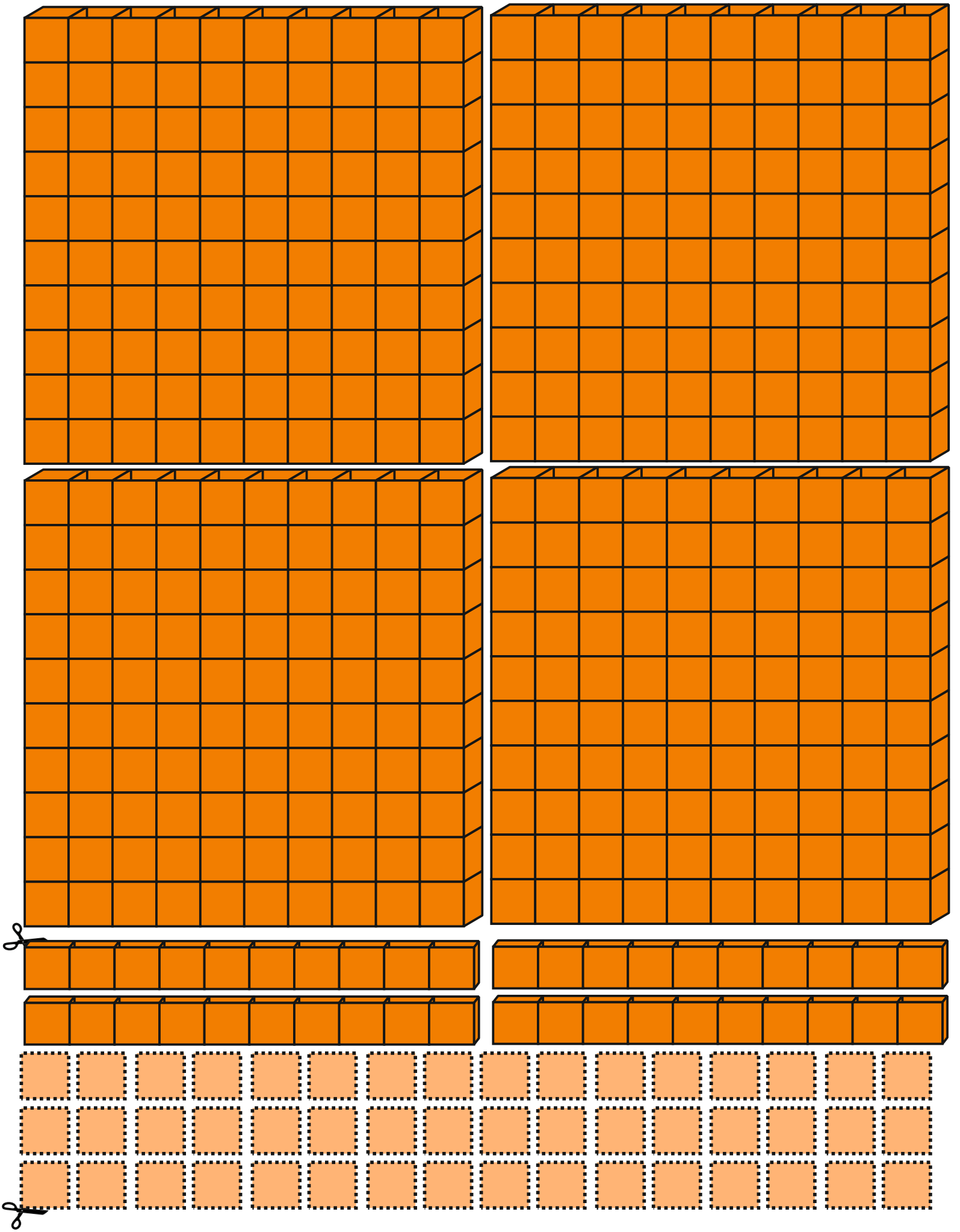

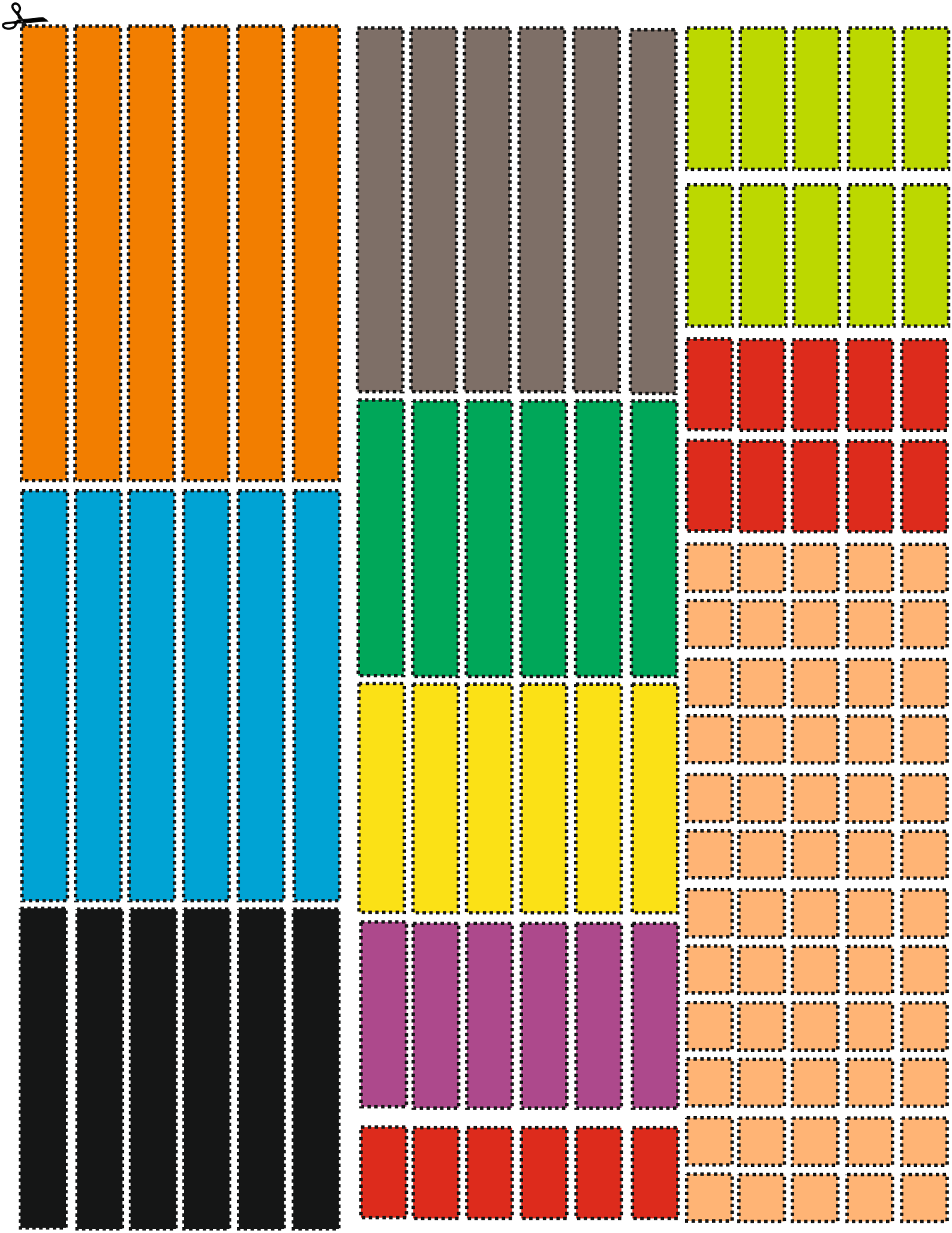

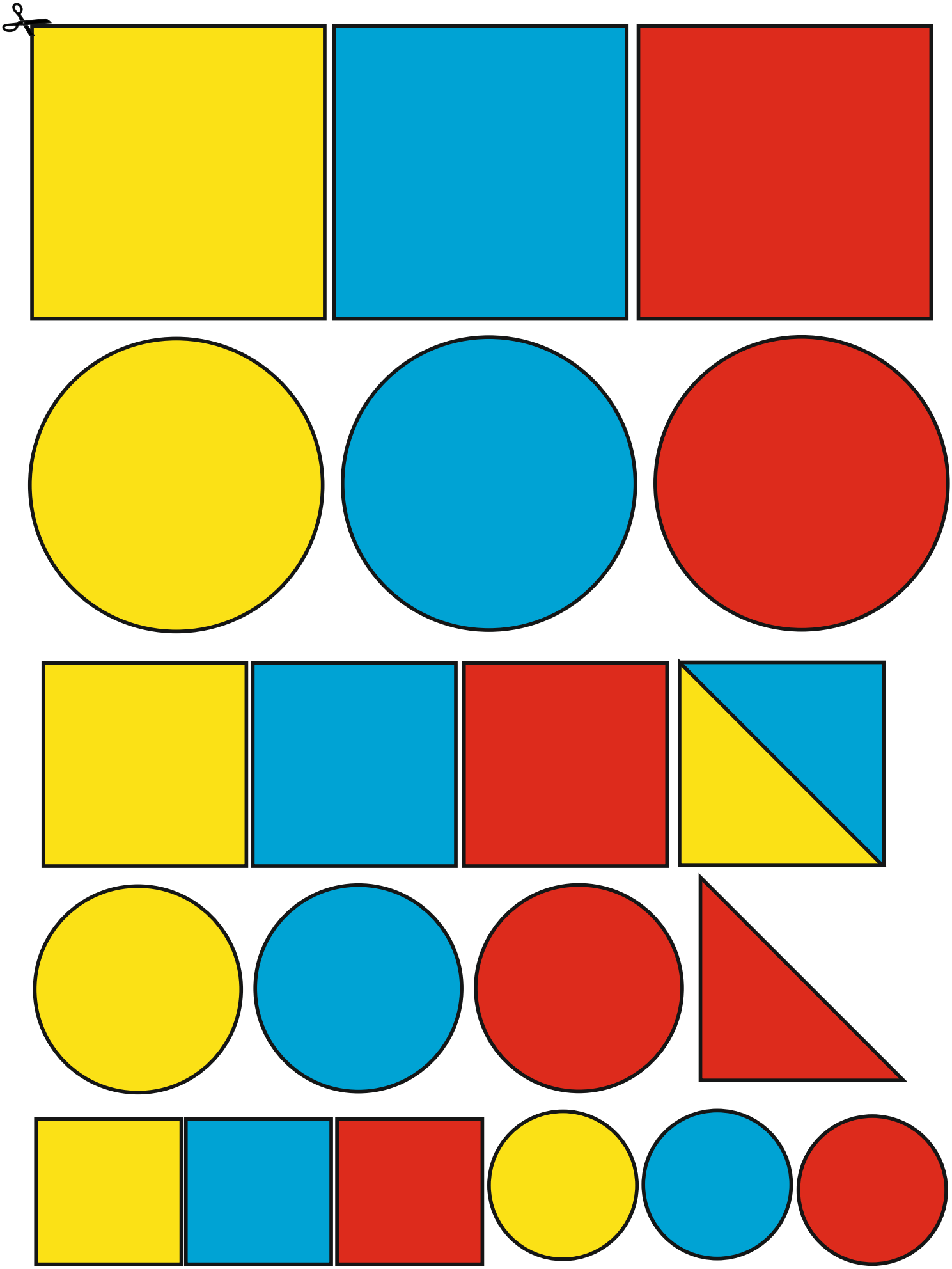

Para usar en las páginas 87, 88, 89 y 90

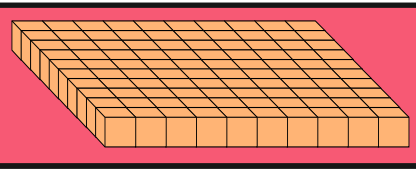	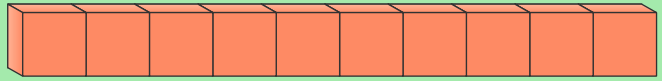	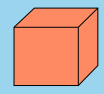	Enunciado numérico C. D. U.
Escribe aquí: ¿cuántas de cien?	Escribe aquí: ¿cuántas de diez?		
Escribe aquí: las de cien¿cuánto valen en total?	Escribe aquí: las de diez,¿cuánto valen en total?		

MATHELUDICAS